HEATHER HARRIES
THE EDUCATION HUB

MATHS

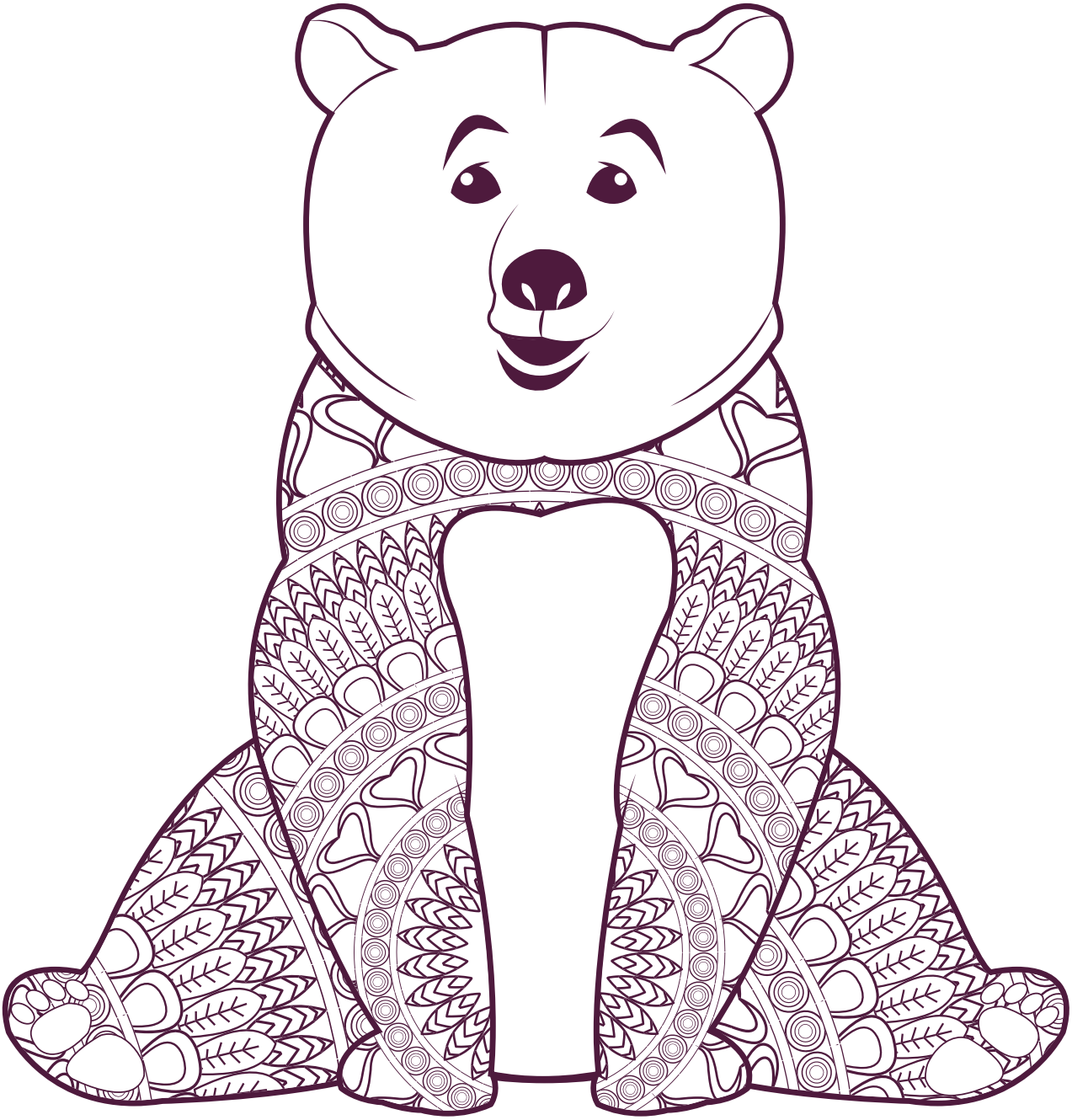

Stage 1 Maths: Ordering

Fill in the missing numbers

35	34			29
30				
	24	23	22	21
	19			
		13	12	
10		8		
	4			1

Stage 1 Maths: Number 1

1 Counting forwards, fill in the missing numbers: /4

10, __, 12, 13, __, 15

__, 23, 24, 25, __

2 Counting backwards, fill in the missing numbers: /4

20, __, 18, __, 16, 15

56, 55, __, __, 52,

3 Identify the number before and after: /4

__, 36, __

__, 21, __

HEATHER HARRIES THE EDUCATION HUB

Stage 1 Maths: Number 2

1

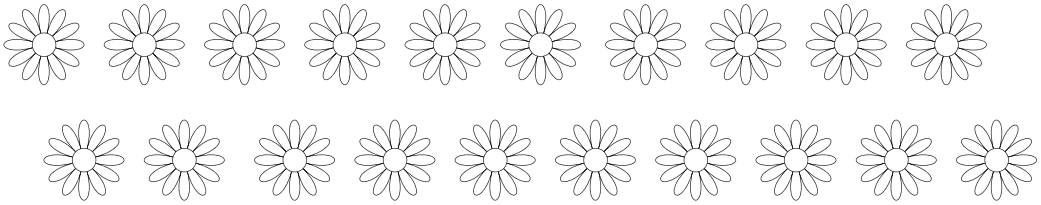

Count and circle groups of 10 flowers: /1

How many flowers in total? /1

How many groups of 10 did you circle? /1

2

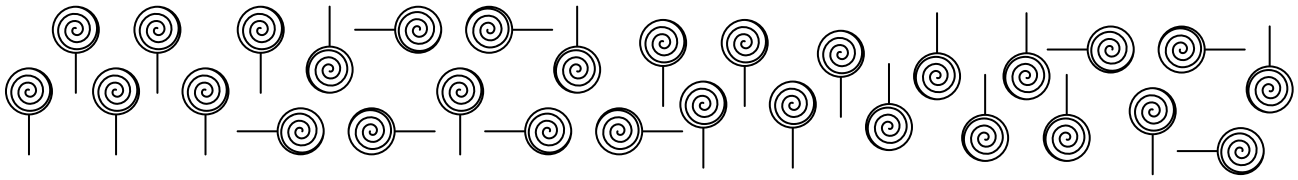

Count and circle groups of 10 lollipops : /1

How many lollipops in total? /1

How many groups of 10 did you circle? /1

HEATHER HARRIES THE EDUCATION HUB

Stage 1 Maths: Number 3

1

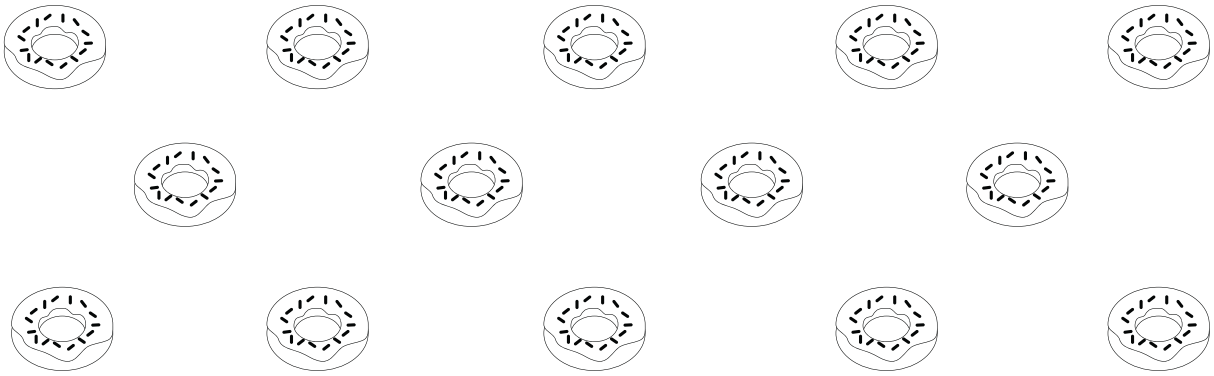

Count the donuts and answer the following questions:

How many donuts in total?

Draw a circle around 10 of the donuts

How many groups of ten did you circle?

How many donuts are not circled?

HEATHER HARRIES THE EDUCATION HUB

Stage 1 Maths: Number 3

2

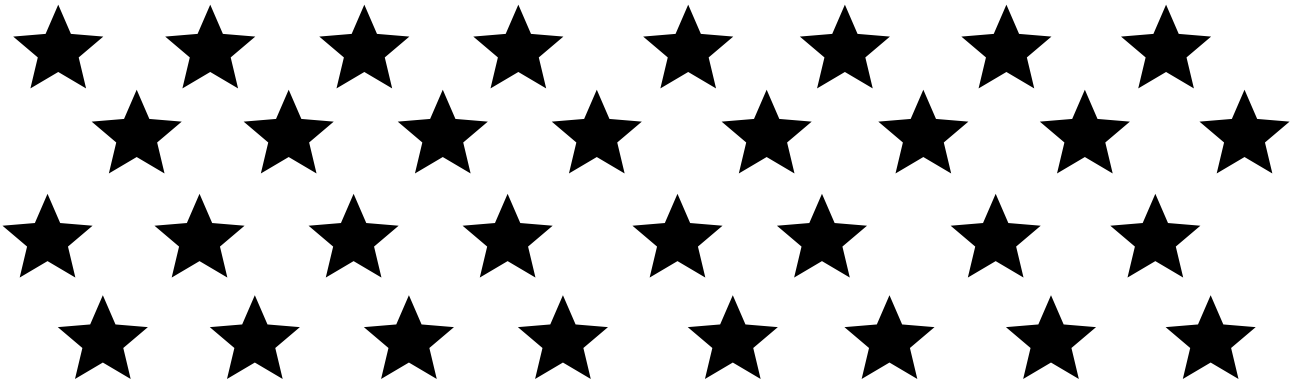

Count the stars and answer the following questions:

How many stars in total?

Draw a circle around groups of 10 stars

How many groups of ten did you circle?

How many stars are not circled?

HEATHER HARRIES
THE EDUCATION HUB

Stage 1 Maths: Number 4

1 Put the following numbers in the correct place value column, and answer the questions:

	Tens	Ones	
32			__ tens and __ ones
86			__ tens and __ ones
5			__ tens and __ ones

2

20 = __ tens and __ ones

98 = __ tens and __ ones

100 = __ tens and __ ones

44 = __ tens and __ ones

HEATHER HARRIES
THE EDUCATION HUB

Stage 1 Maths: Number 5

1

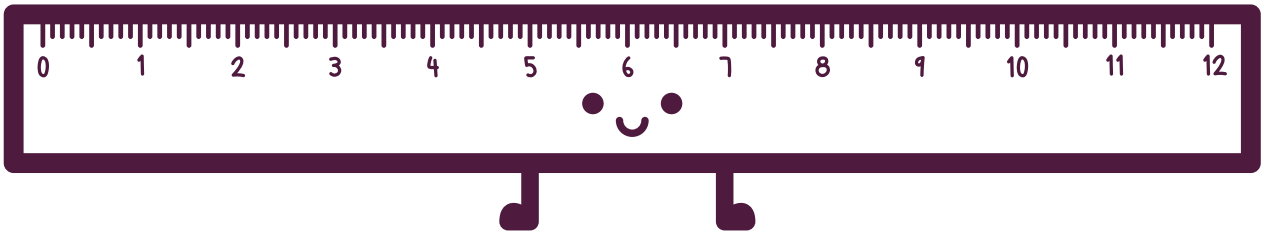

Using coloured pencils, circle the following numbers on the number line below: /3

5 = blue
8 = yellow
0 = red

2

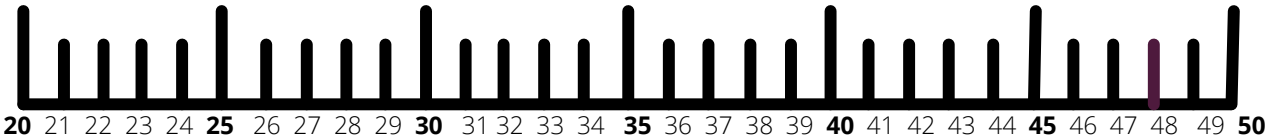

35 = blue
38 = yellow
41 = red /3

HEATHER HARRIES THE EDUCATION HUB

Stage 1 Maths: Place Value

Find the number and complete the following

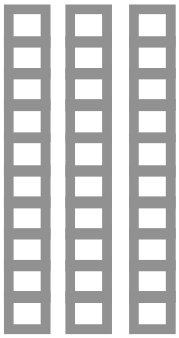

= .....

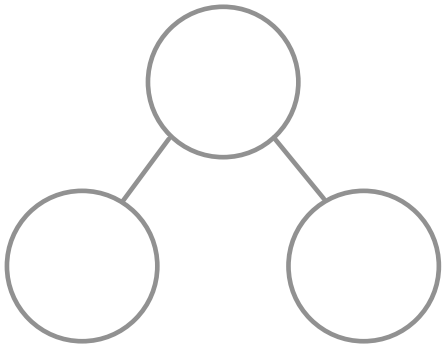

Tens	Ones

Expand the number:

____ + ____ = ____

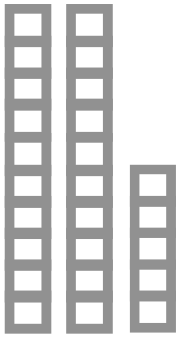

= .....

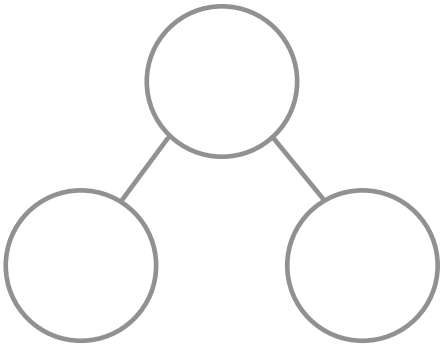

Tens	Ones

Expand the number:

____ + ____ = ____

Stage 1 Maths: Place Value

Find the number and complete the following

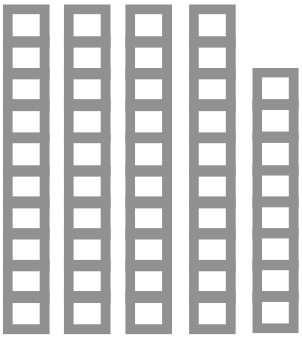

= .....

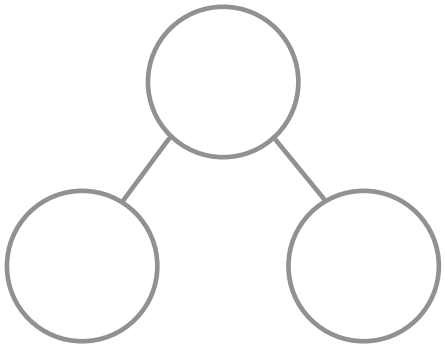

Tens	Ones

Expand the number:

____ + ____ = ____

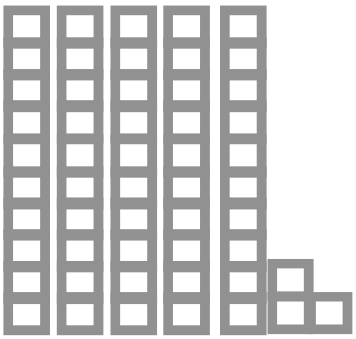

= .....

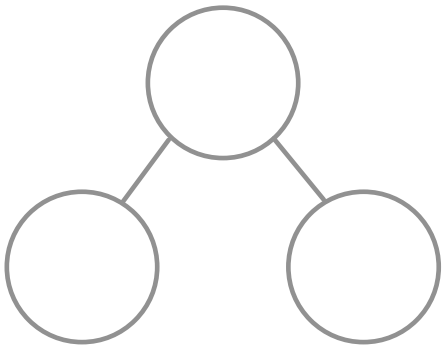

Tens	Ones

Expand the number:

____ + ____ = ____

Stage 1 Maths: Place Value 1

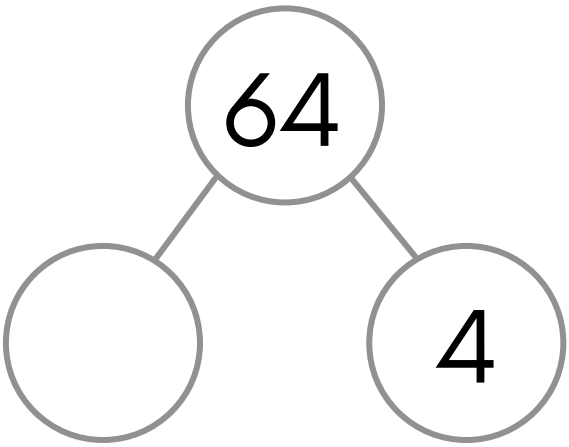

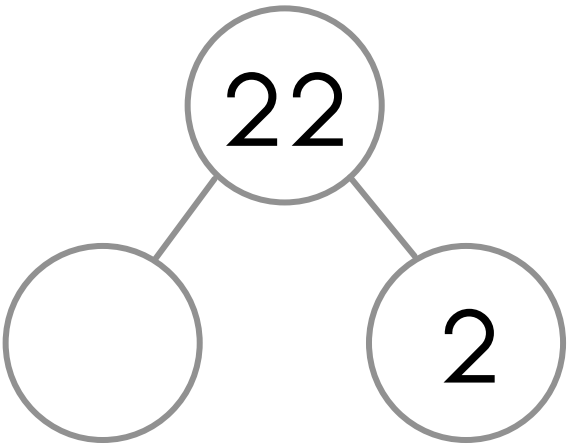

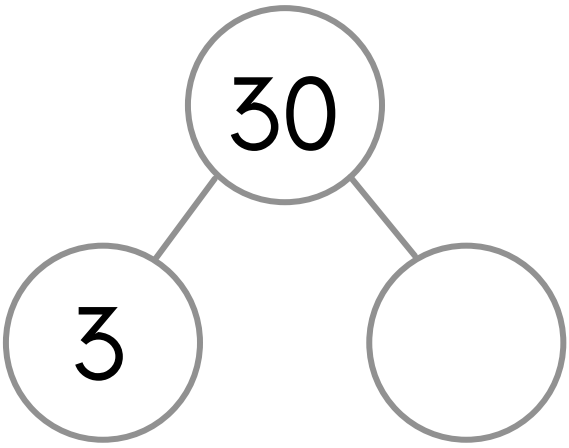

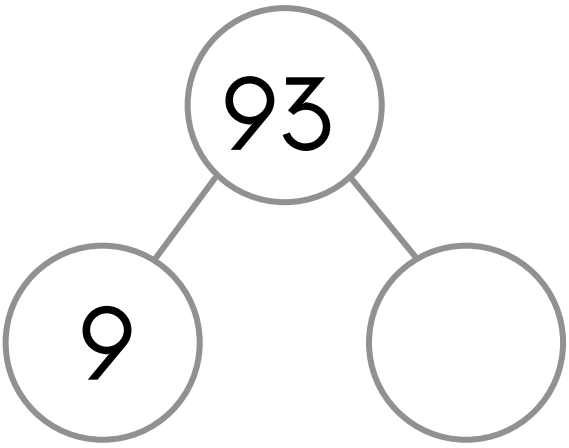

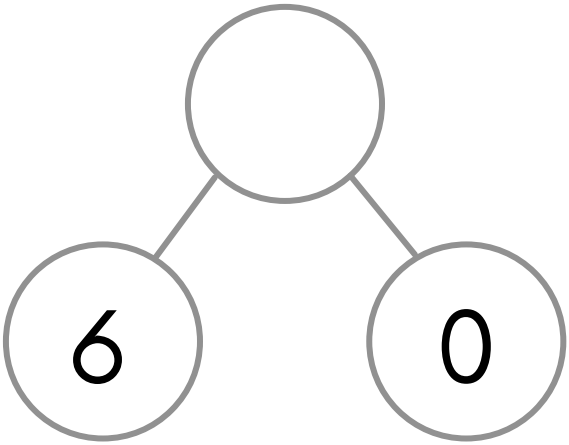

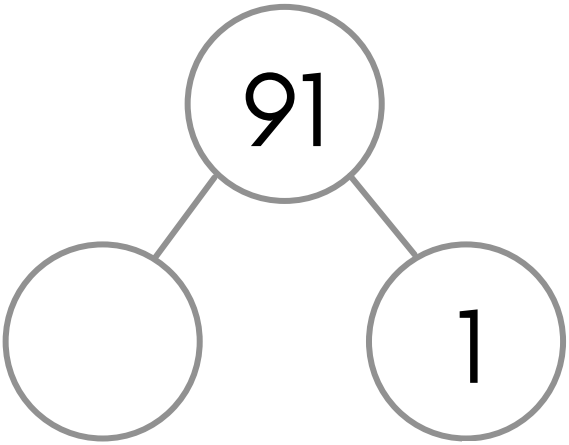

Use the part-whole model to complete the following: /6

HEATHER HARRIES
THE EDUCATION HUB

Stage 1 Maths: Place Value 1

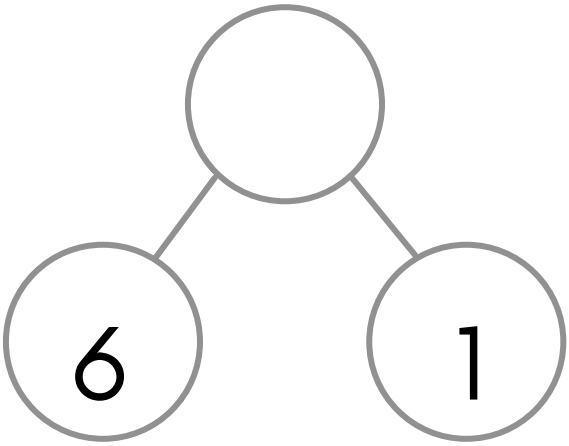

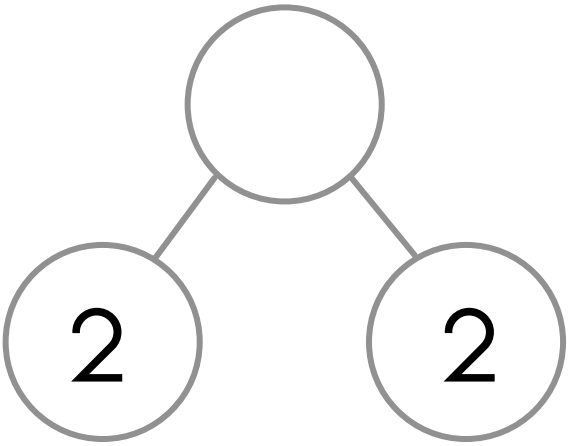

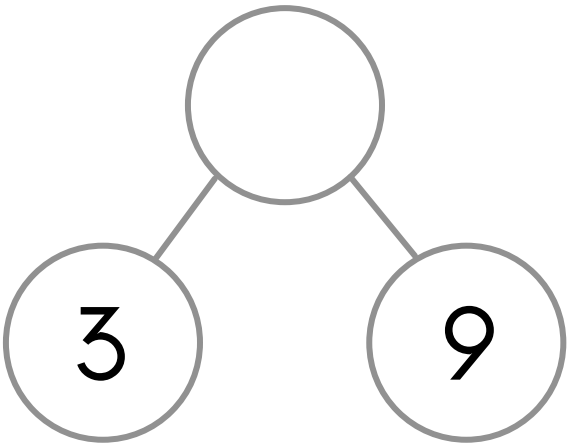

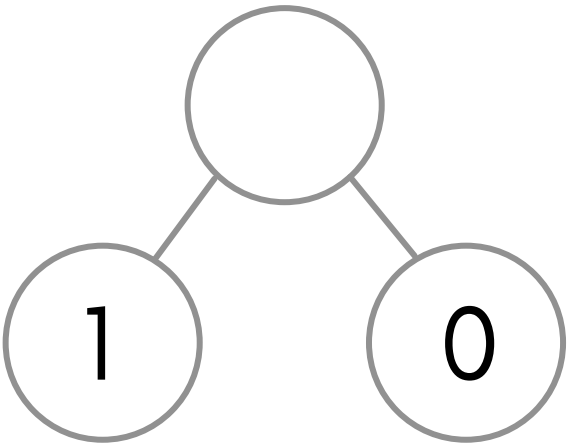

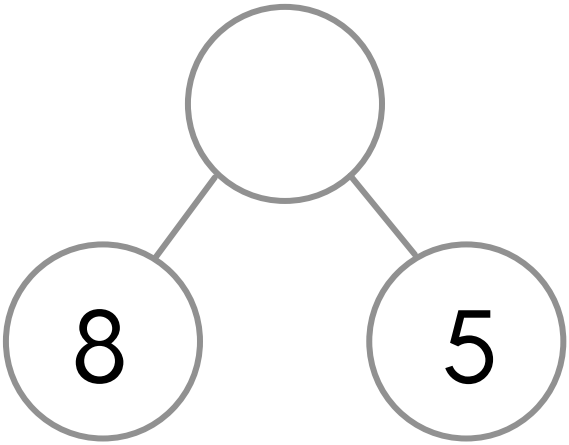

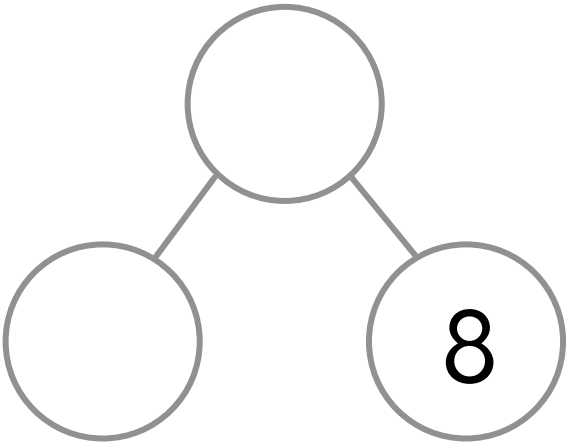

Use the part-whole model to complete the following:

HEATHER HARRIES
THE EDUCATION HUB

Stage 1 Maths: Place Value 1

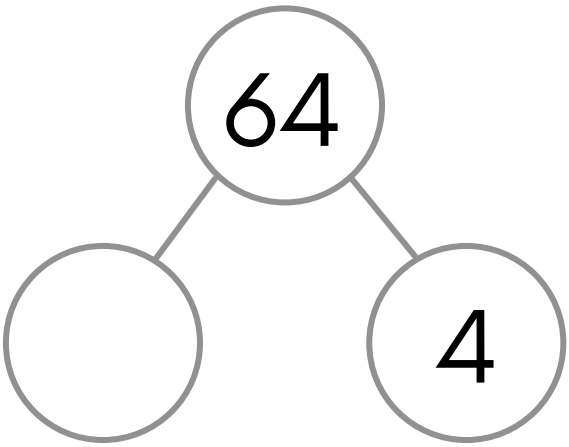

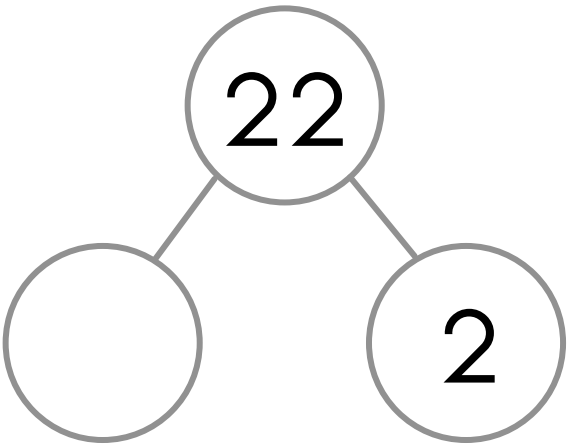

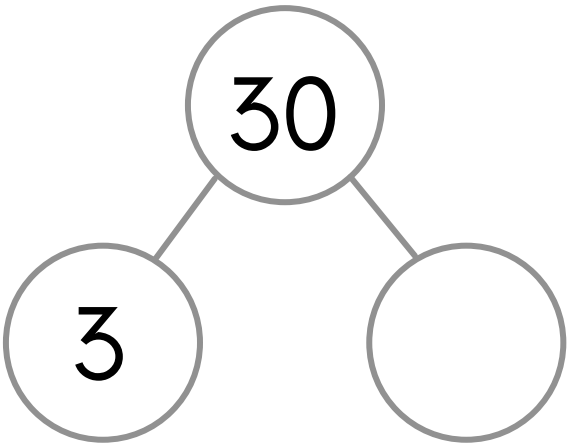

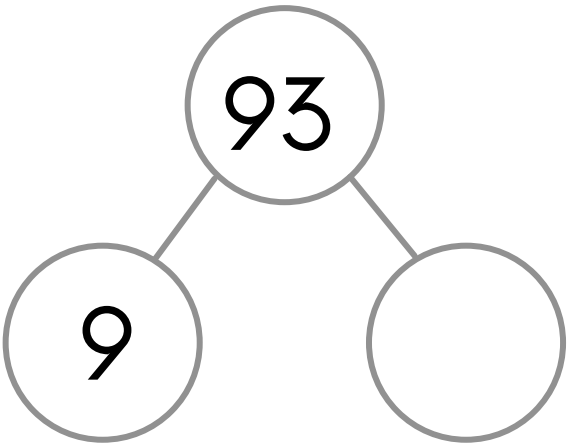

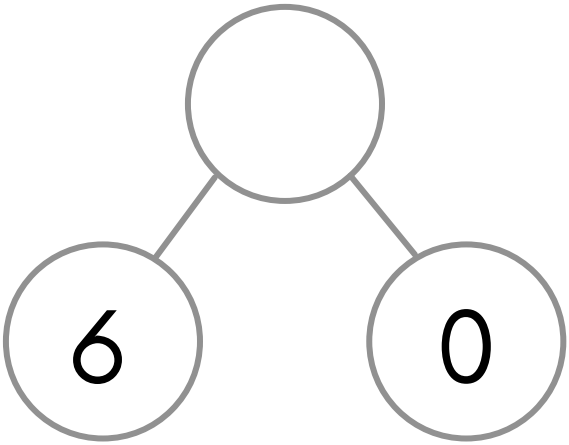

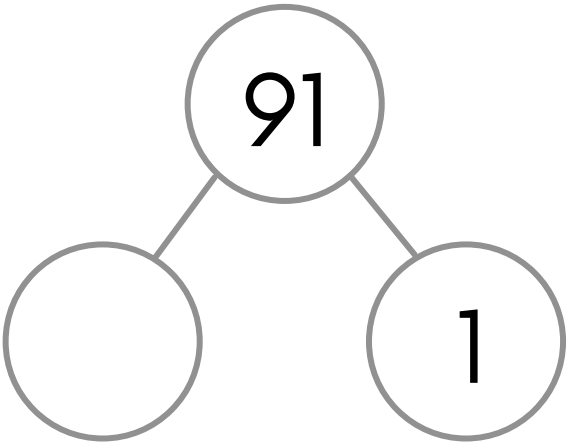

Use the part-whole model to complete the following:

Stage 1 Maths: Place Value

Write the value of the underlined number:

1. 3<u>4</u> = 30
2. 7<u>0</u> .....
3. 1<u>2</u> .....
4. <u>6</u>9 .....
5. <u>5</u>6 .....
6. <u>7</u> .....
7. 8<u>8</u> .....
8. <u>6</u>2 .....
9. 1<u>0</u> .....
10. <u>4</u>9 .....

Stage 1 Maths: Place Value

Write the value of the underlined number:

1. 34 = 30
2. 70 .....
3. 12 .....
4. 69 .....
5. 56 .....
6. 7 .....
7. 88 .....
8. 62 .....
9. 10 .....
10. 49 .....

Stage 1 Maths: Place Value

Partition these numbers into their tens and ones place value.

1 45

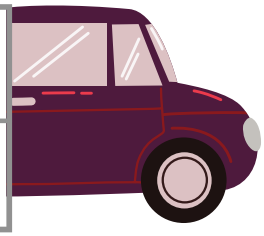

Tens	Ones

2 16

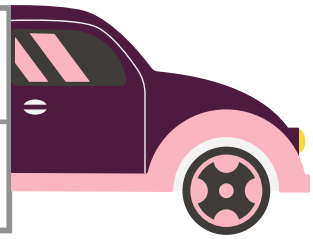

Tens	Ones

3 5

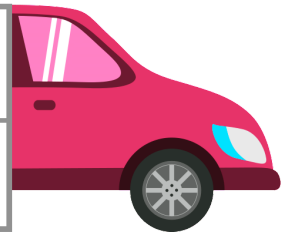

Tens	Ones

4 93

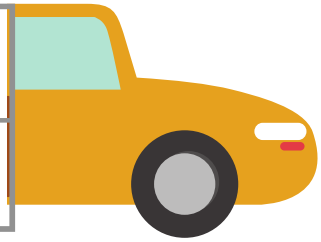

Tens	Ones

5 55

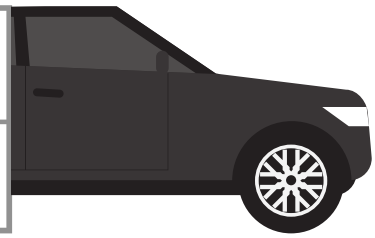

Tens	Ones

HEATHER HARRIES
THE EDUCATION HUB

Stage 1 Maths: Place Value

Partition these numbers into their hundreds, tens and ones place value.

1 138

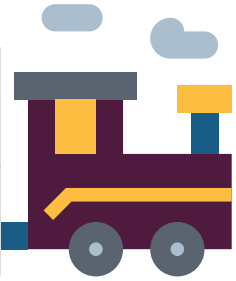

Hundreds	Tens	Ones

2 530

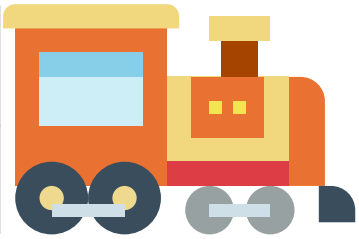

Hundreds	Tens	Ones

3 904

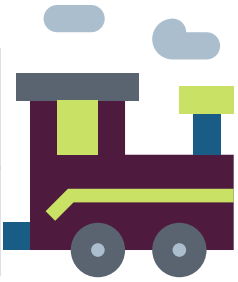

Hundreds	Tens	Ones

4 62

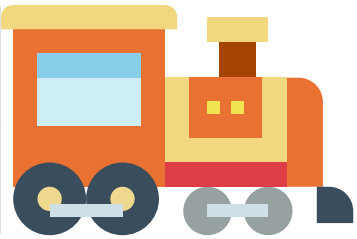

Hundreds	Tens	Ones

5 446

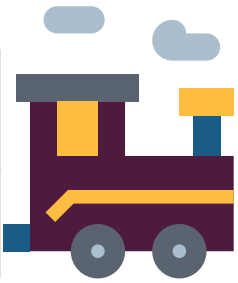

Hundreds	Tens	Ones

Stage 1 Maths: Place Value

1.

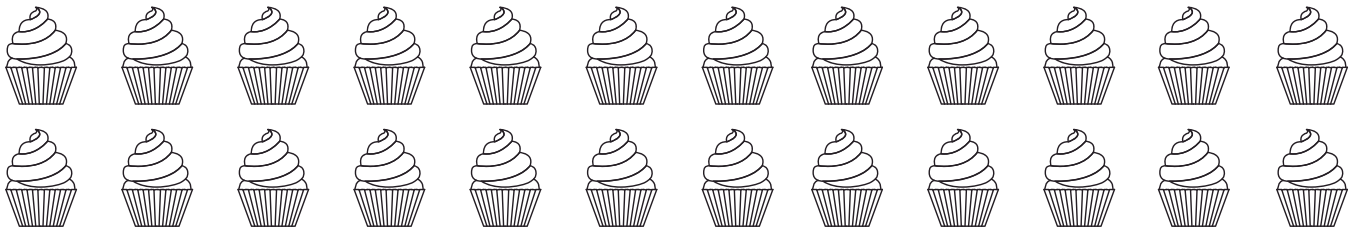

Count the total number of cupcakes: .....

2. Use a RED pencil and circle groups of ten above.

3. How many groups of ten did you circle? .....

4. How many were left over? .....

5.

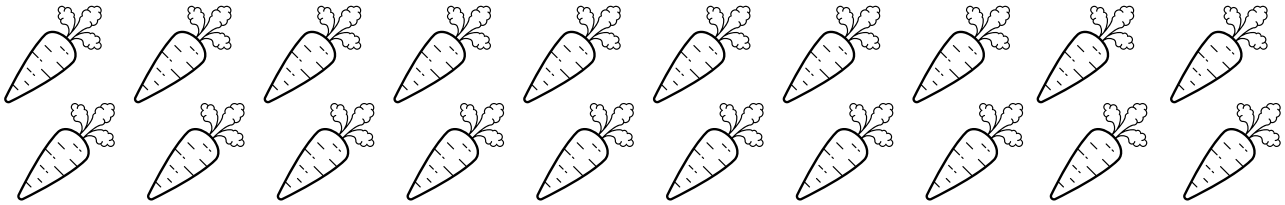

Count the total number of carrots: .....

6. Use a RED pencil and circle groups of ten above.

7. How many groups of ten did you circle? .....

8. How many were left over? .....

Stage 1 Maths: Number 2

1

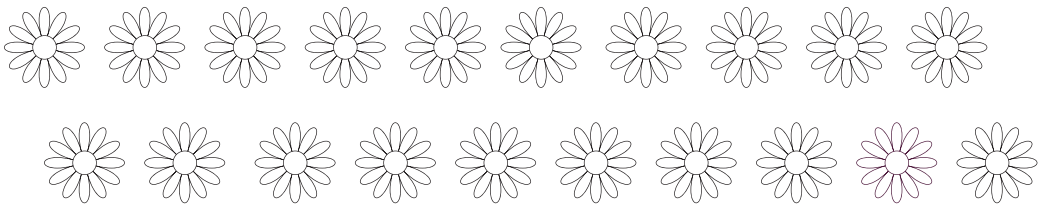

Count and circle groups of 10 flowers: /1

How many flowers in total? /1

How many groups of 10 did you circle? /1

2

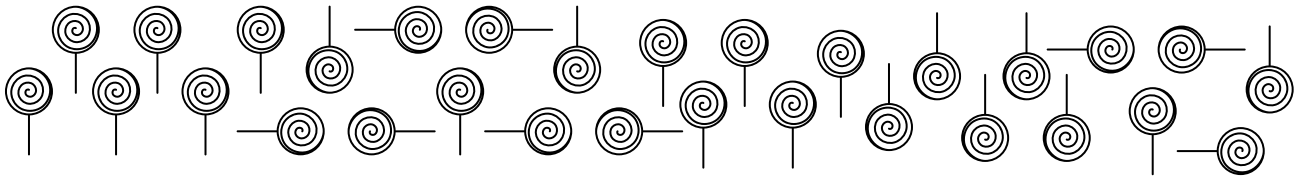

Count and circle groups of 10 lollipops : /1

How many lollipops in total? /1

How many groups of 10 did you circle? /1

Stage 1 Maths: 3D Space

1 Match the shapes to their correct name:

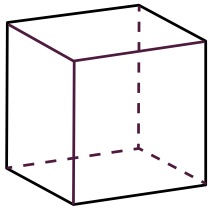

Cone

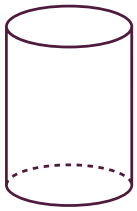

Sphere

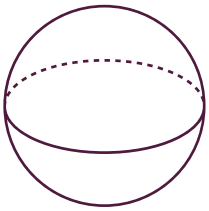

Cube

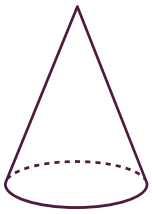

Cylinder

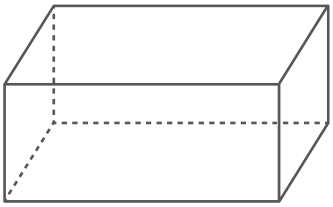

Rectangular prism

Stage 1 Maths: 3D Space

1 Match the shapes to their correct name:

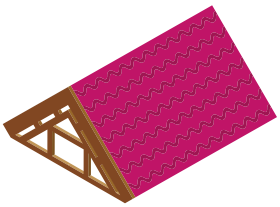

Cylinder

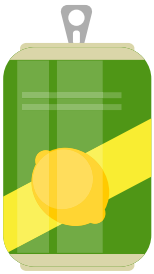

Cone

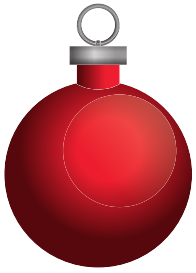

Cube

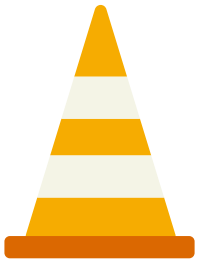

Triangular prism

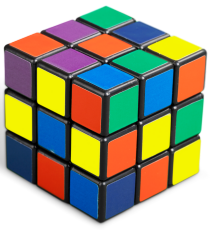

Sphere

Real Life Object 3D Shapes - Triangle Based P'yramid

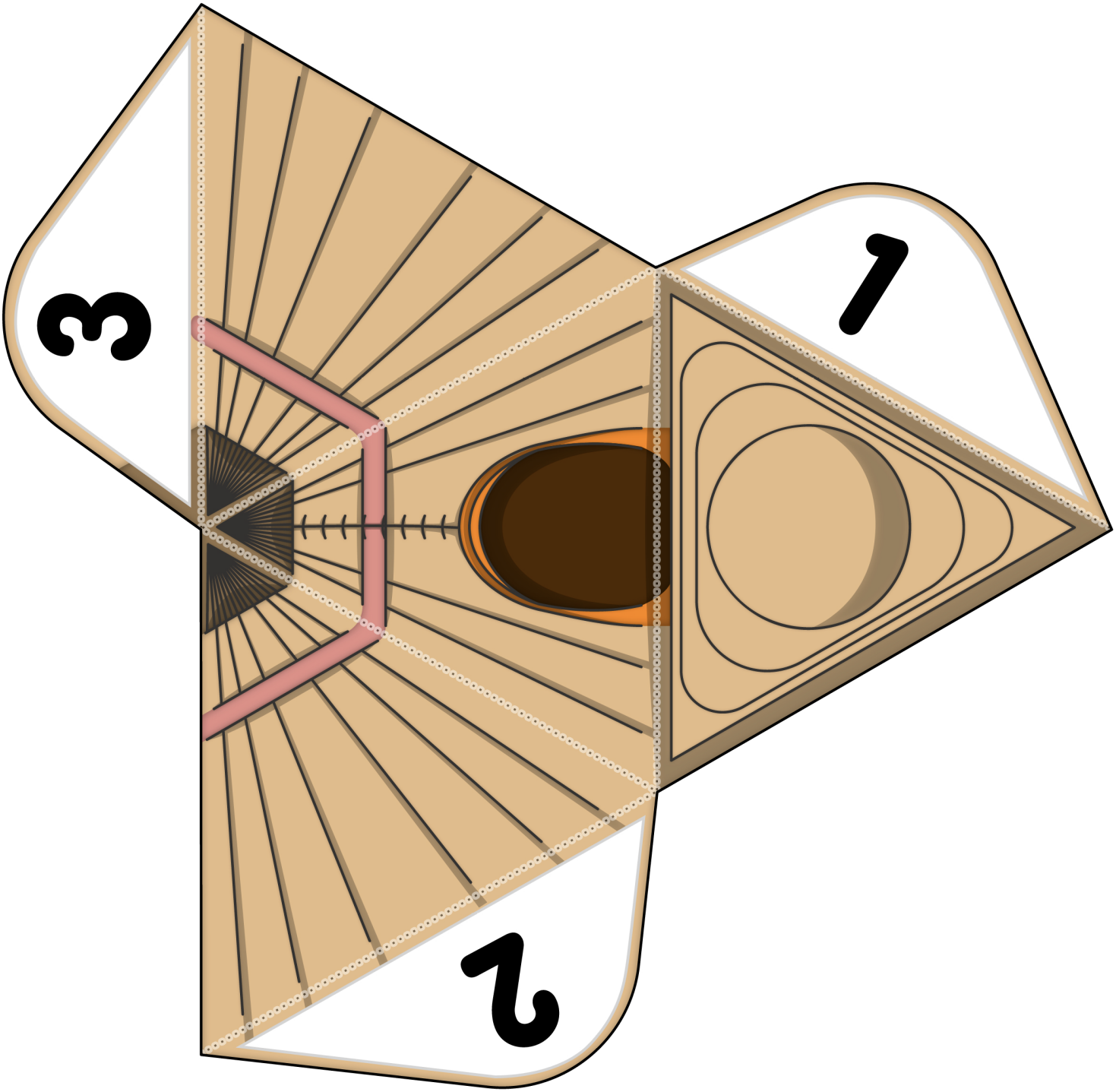

Real Life Object 3D Shapes - Triangular Prism Tent

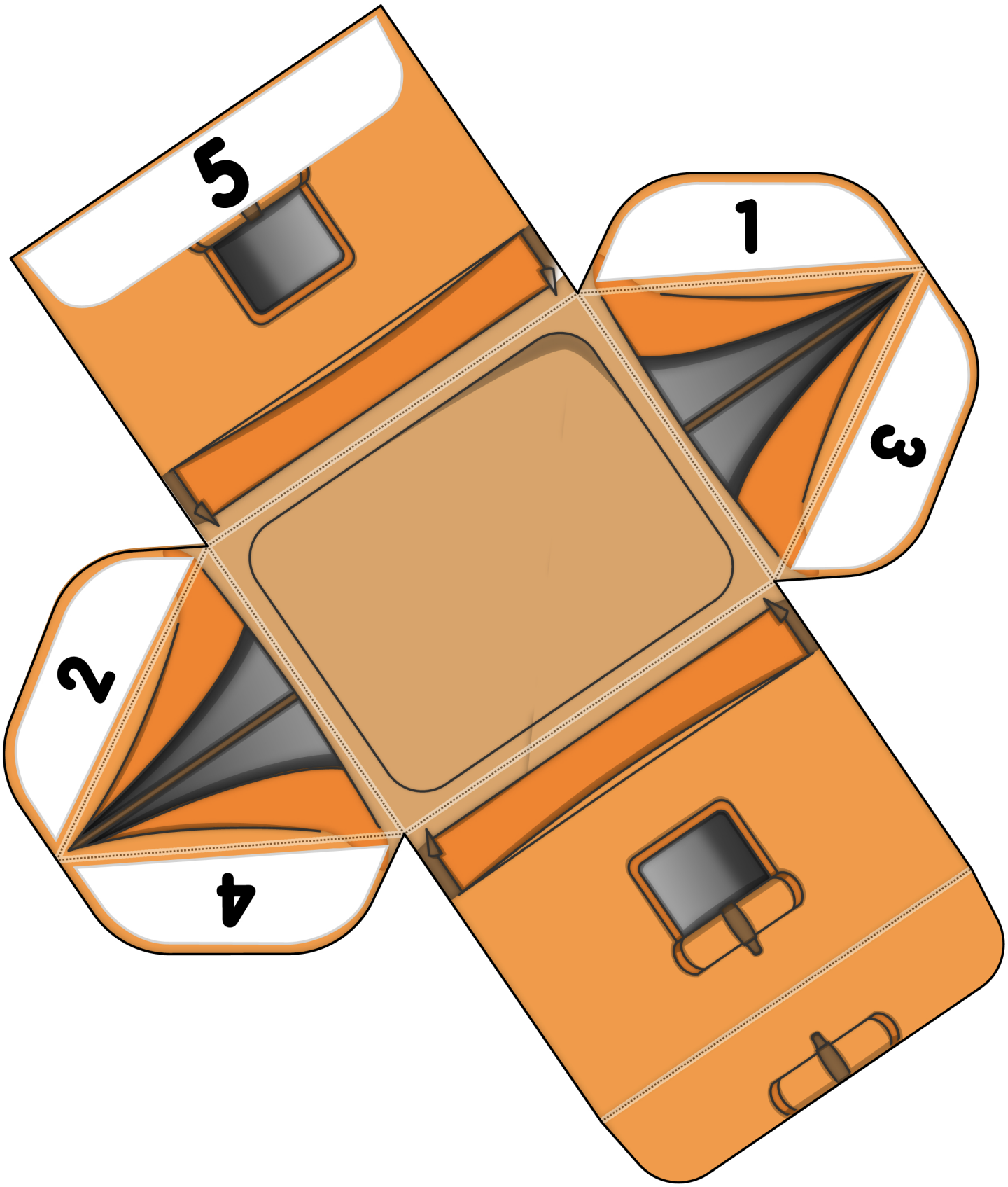

Real Life Object 3D Shapes - Cube Packing Box

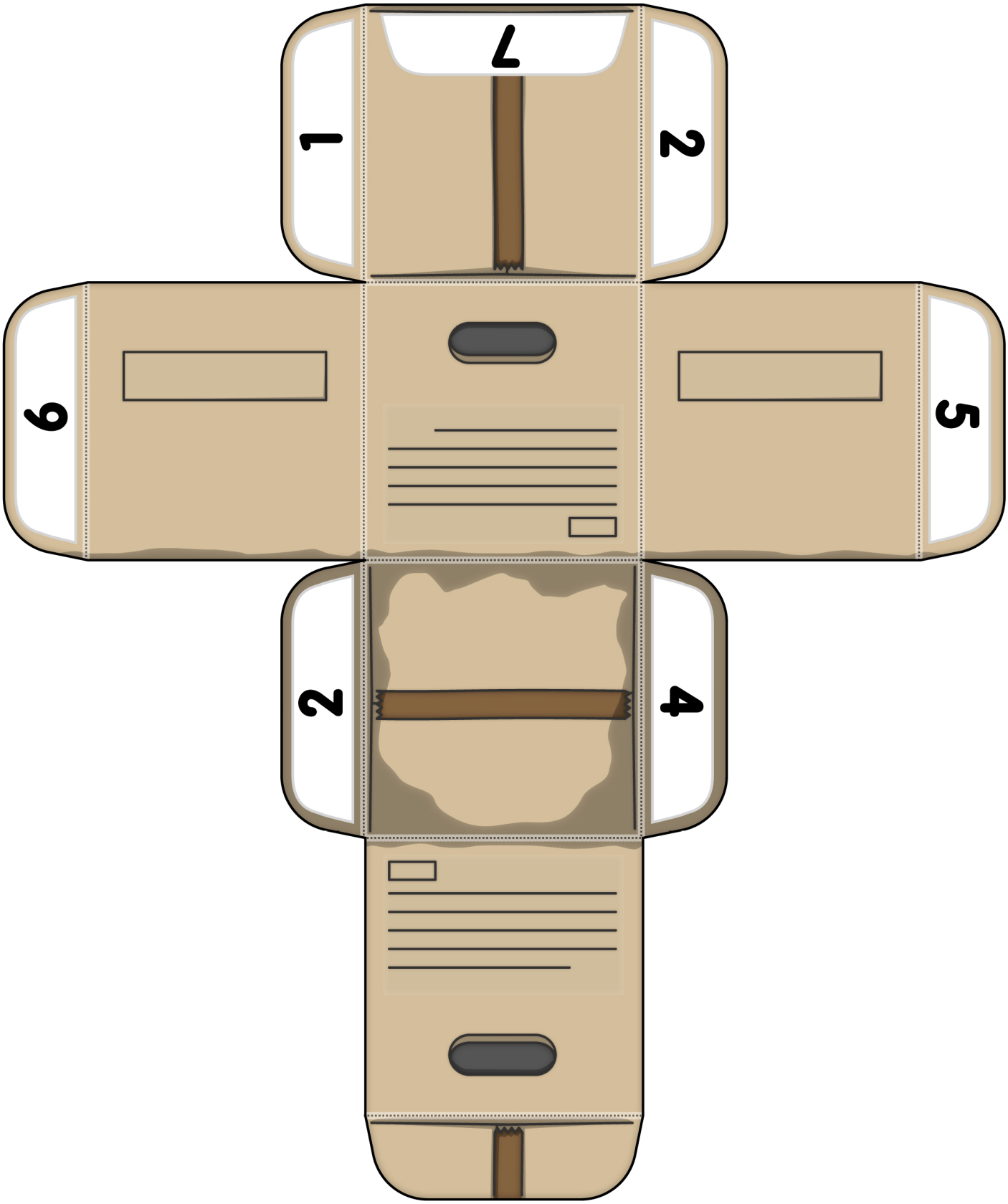

Real Life Object 3D Shapes - Cone

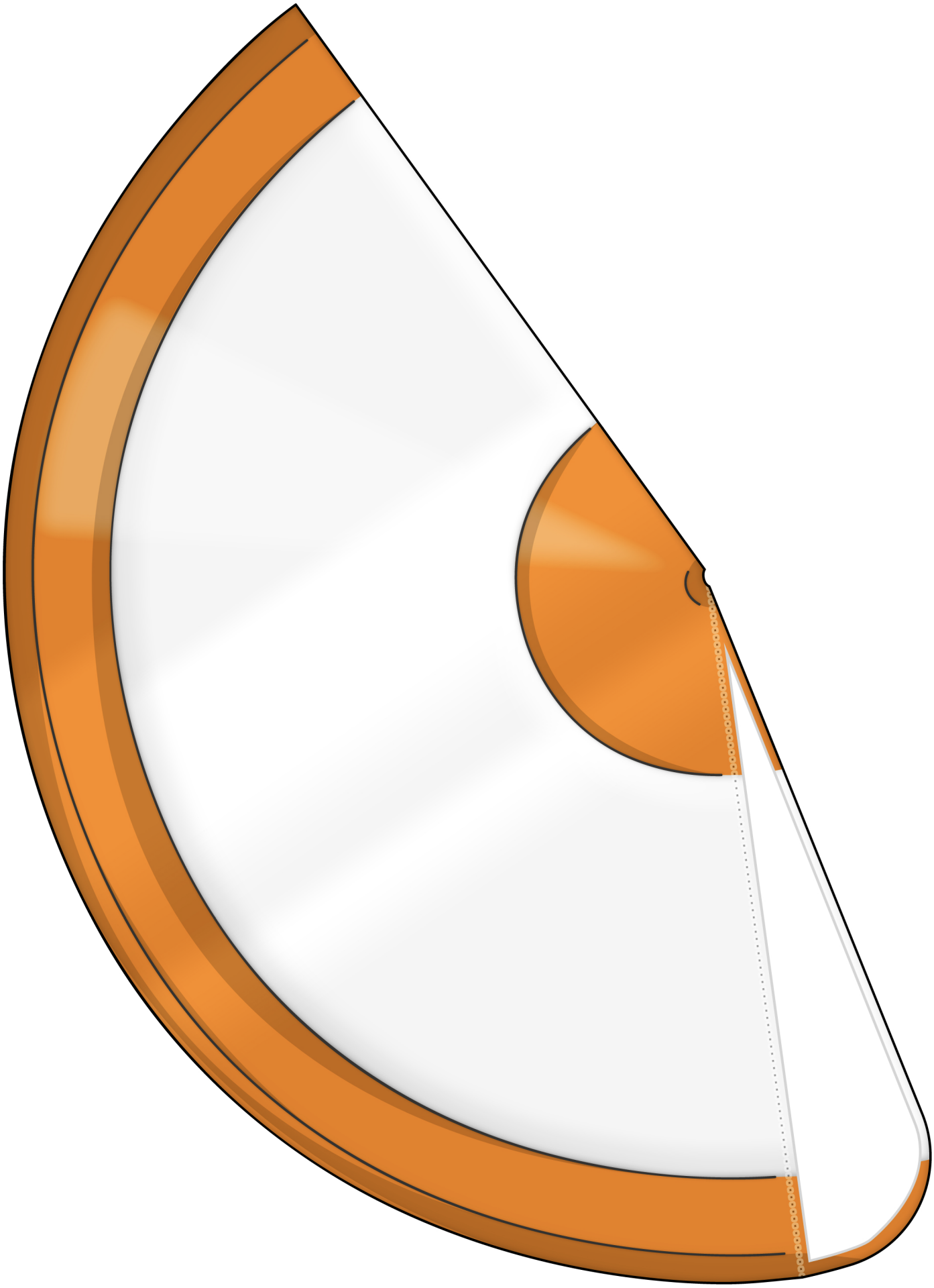

Stage 1 Maths: 3D Space 3

3

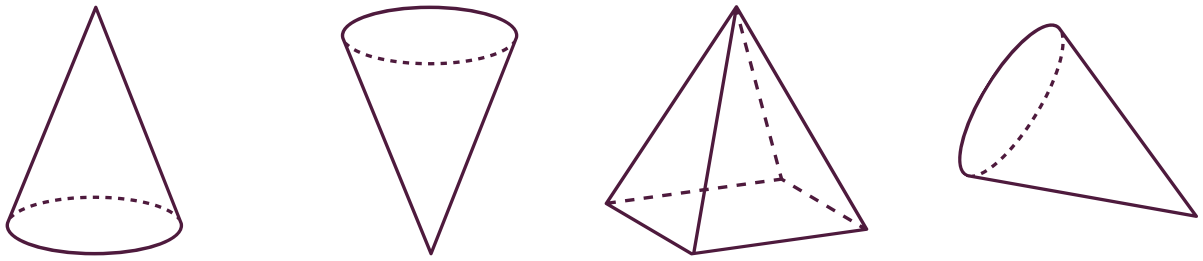

Circle all the cones below:

4

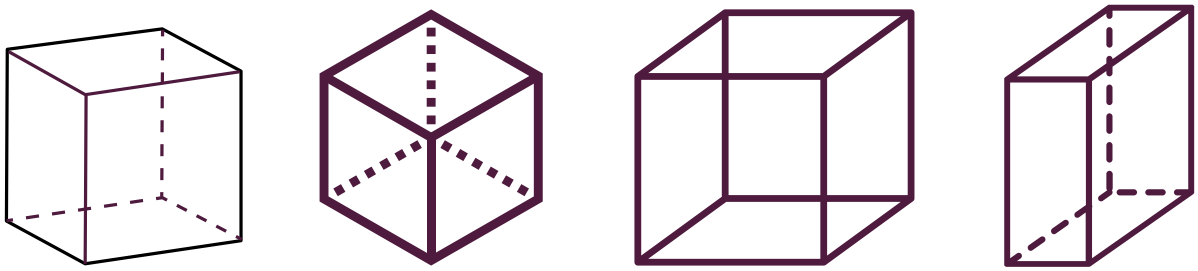

Circle all the cubes below:

5

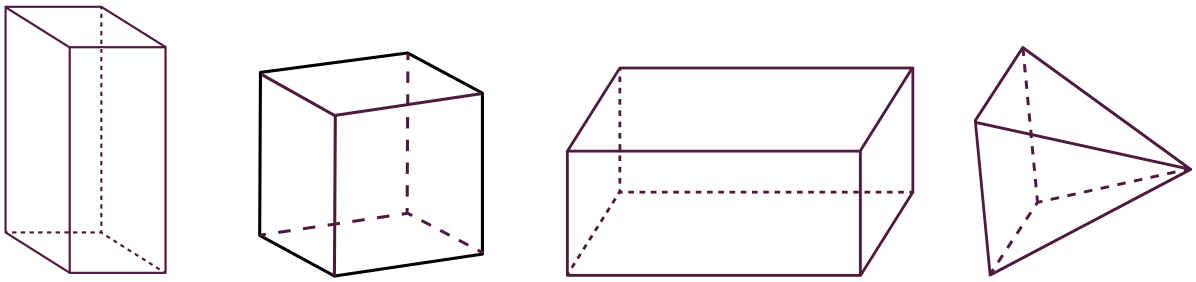

Circle all the rectangular prisms below:

Stage 1 Maths: 3D Space 3

1

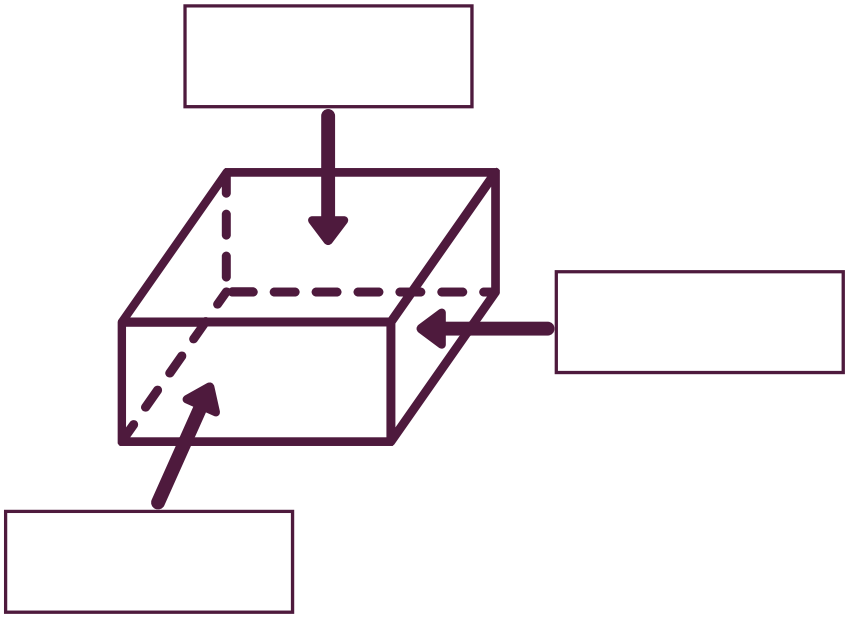

Using the terms TOP, SIDE and FRONT, label the *views* of this rectangular prism:

2

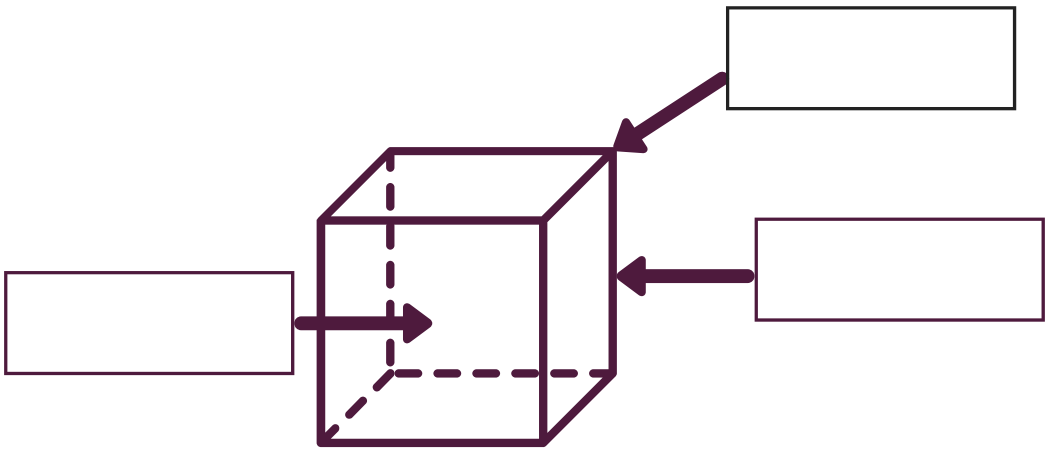

Label the cube using the terms FACE, EDGE and VERTICE:

HEATHER HARRIES
THE EDUCATION HUB

Stage 1 Maths: 3D Space 2

1 Fill in the table below for each shape:

Shape	Faces	Edges	Vertices
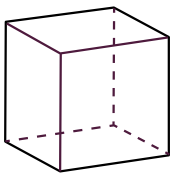			
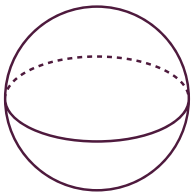			
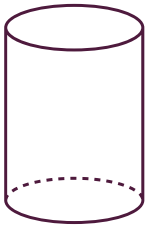			
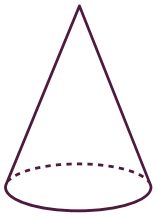			

HEATHER HARRIES THE EDUCATION HUB

Stage 1 Maths: 3D Space 4

1

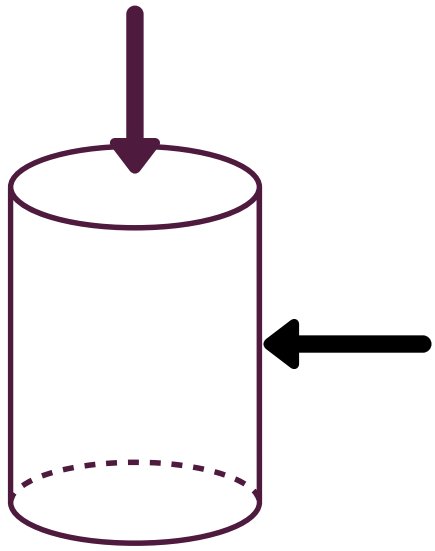

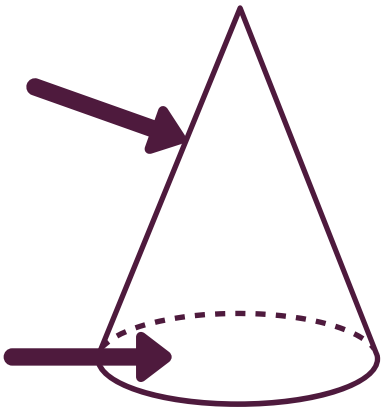

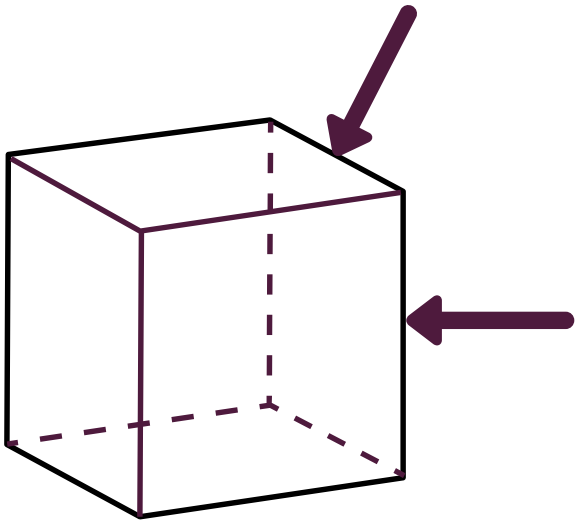

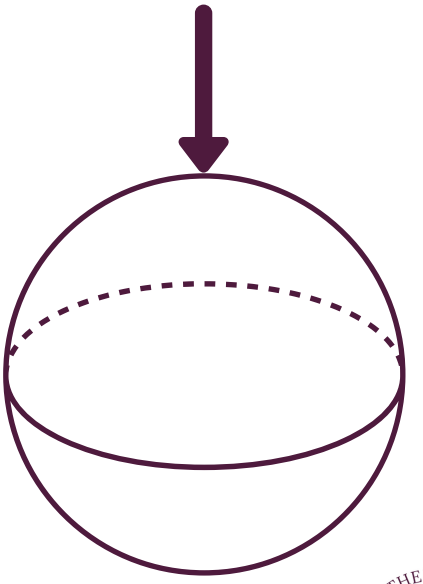

Label the following surfaces as either FLAT or CURVED.

HEATHER HARRIES
THE EDUCATION HUB

Stage 1 Maths: 3D Space 2

2 Fill in the table below for each shape:

Shape	Flat surfaces	Curved surfaces
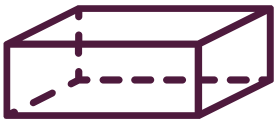		
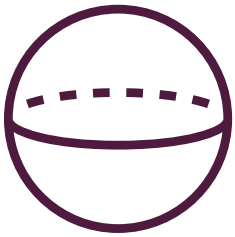		
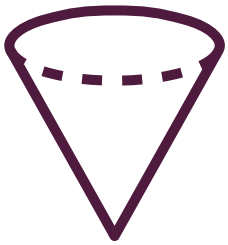		
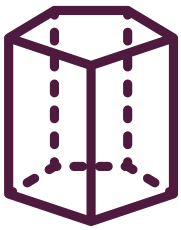		

Stage 1 Maths: 3D Space 4

Identify and draw the shape being described below:

Description	Shape name	Draw shape
I have 6 square faces		
I have 1 flat surface and 1 curved surface		
I have 2 flat surfaces and 1 curved surface		
I have 1 flat surface		

HEATHER HARRIES THE EDUCATION HUB

Stage 1 Maths: Position 1

LEFT & RIGHT

1

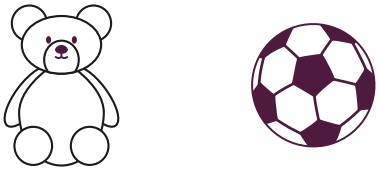

Where is the ball in reference to the other objects?
Circle the correct answer.

RIGHT

LEFT

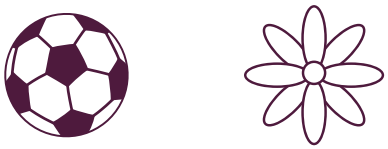

RIGHT

LEFT

2

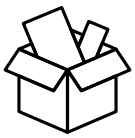

Draw a ball to the LEFT of the box:

Draw a ball to the RIGHT of the box:

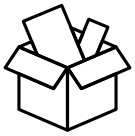

3

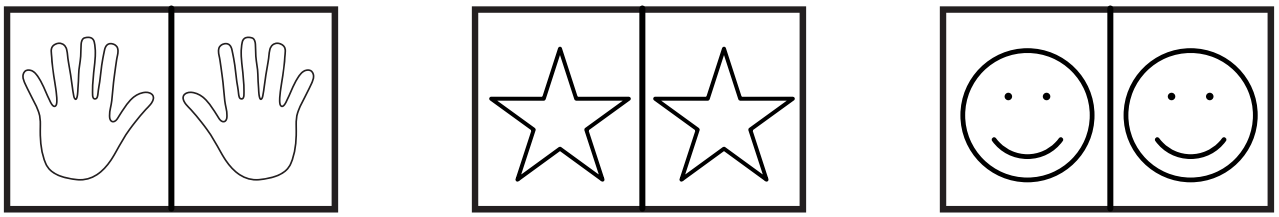

Colour the LEFT picture of each pair:

Stage 1 Maths: Position 2

LEFT & RIGHT

The tortoise wants to leave his house, to visit his friend, the hare, at her house. List detailed directions below for the tortoise. Some example words are given below:

LEFT RIGHT FORWARDS FULL TURN HALF TURN

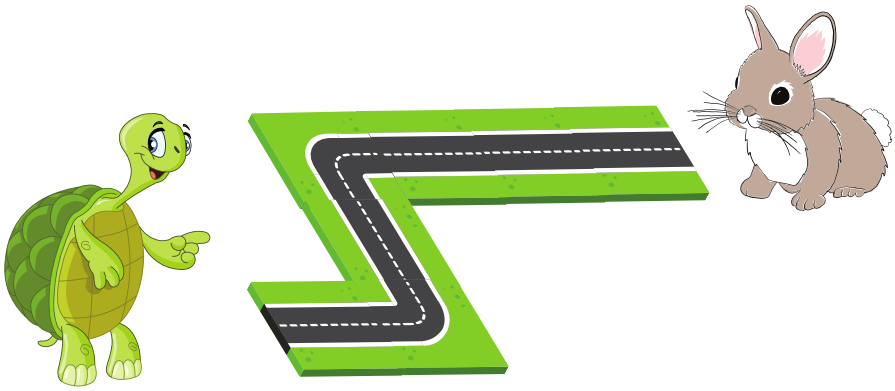

Colour the RIGHT picture of each pair: /2

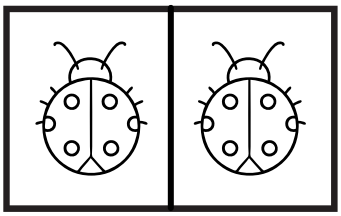

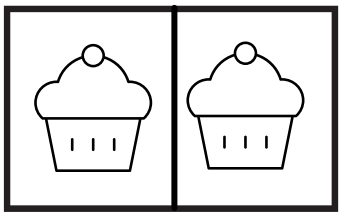

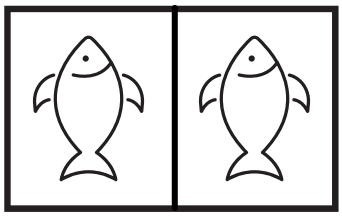

Stage 1 Maths: Position 3

1 Write the following words in the correct blank space, to describe the position:

LEFT RIGHT UNDER BETWEEN

INSIDE ABOVE

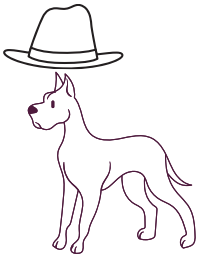

The hat is _____ the dog .

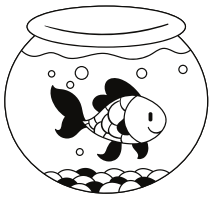

The fish is _____ the fish bowl.

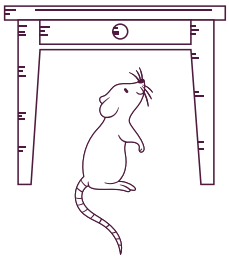

The mouse is _____ the table.

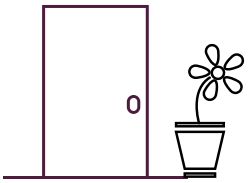

The flower pot is to the _____ of the door.

HEATHER HARRIES THE EDUCATION HUB

Stage 1 Maths: Position 4

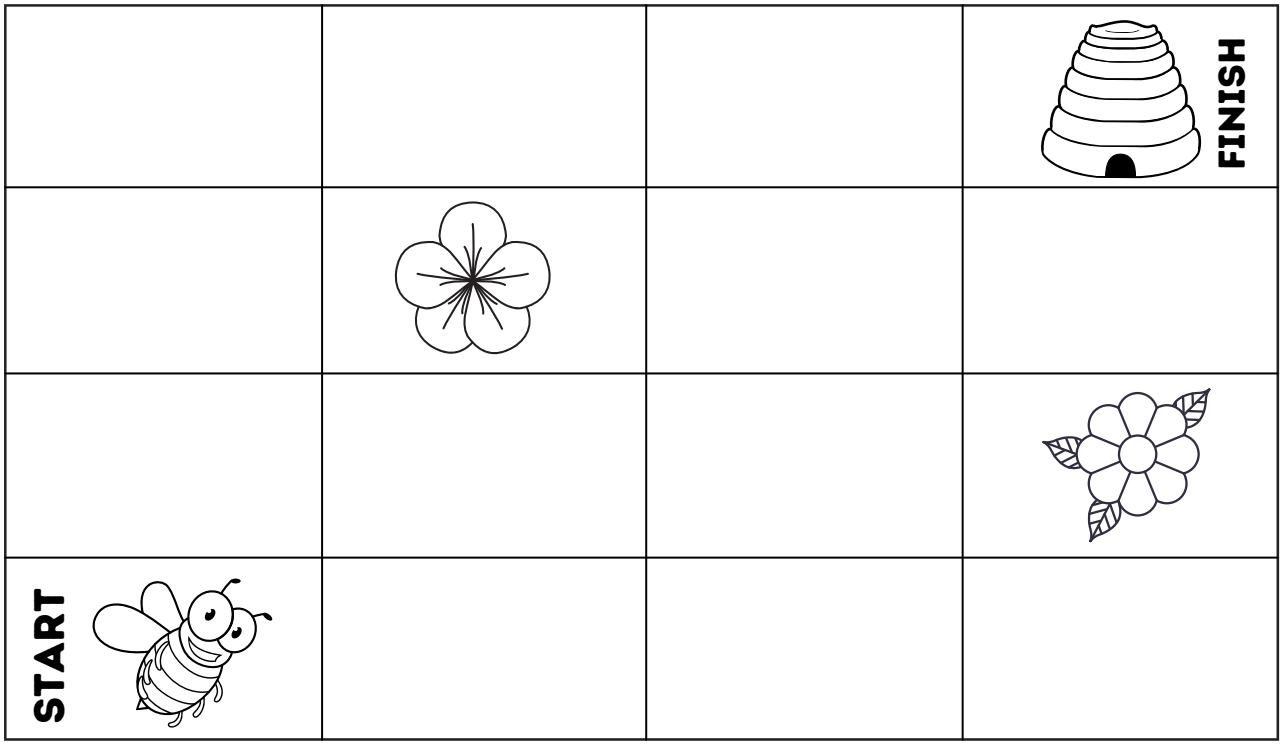

Use the grid below to create your own path between the bee and beehive.

Number your steps in the boxes below, and describe your path, including appropriate position terminology.

☐ _____

☐ _____

☐ _____

☐ _____

☐ _____

☐ _____

Stage 1 Maths: Length

1 Circle the formal unit(s) of measurement

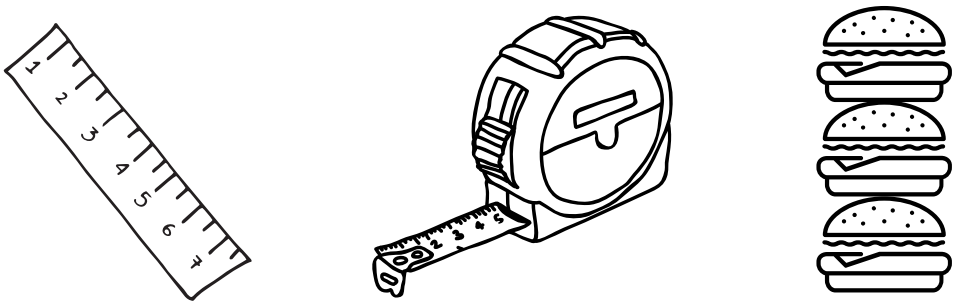

/1

2 Circle the shortest person

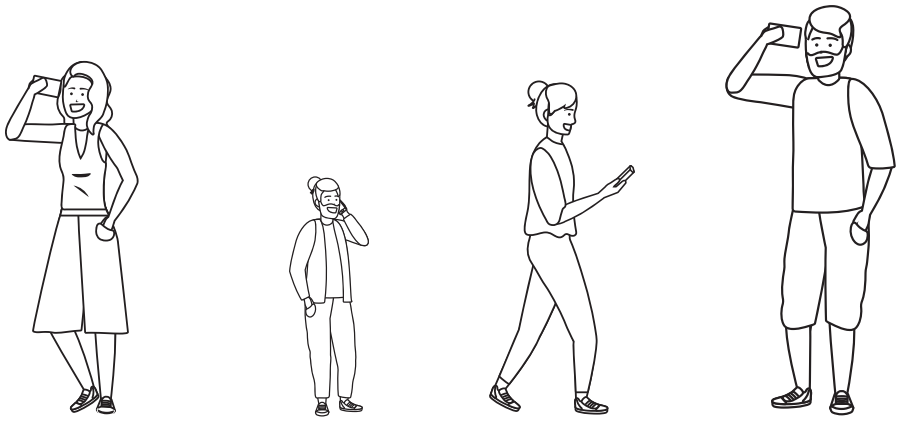

/1

3 Circle the longest line

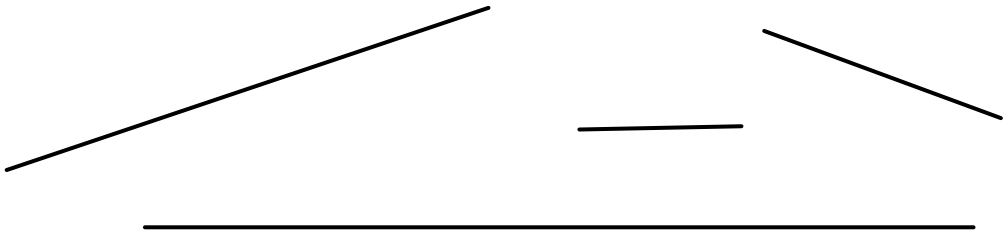

/1

HEATHER HARRIES
THE EDUCATION HUB

Stage 1 Maths: Length

4

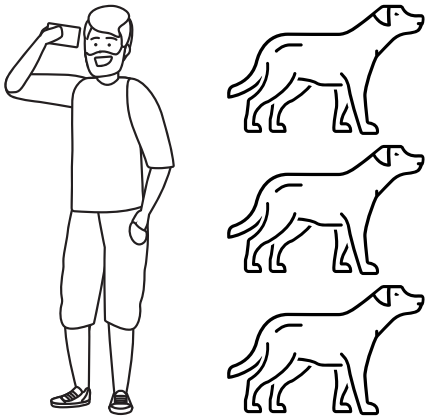

How tall is the boy? Include the unit of measurement /1

5 Using an informal unit of measurement, estimate the length of your desk /1

6

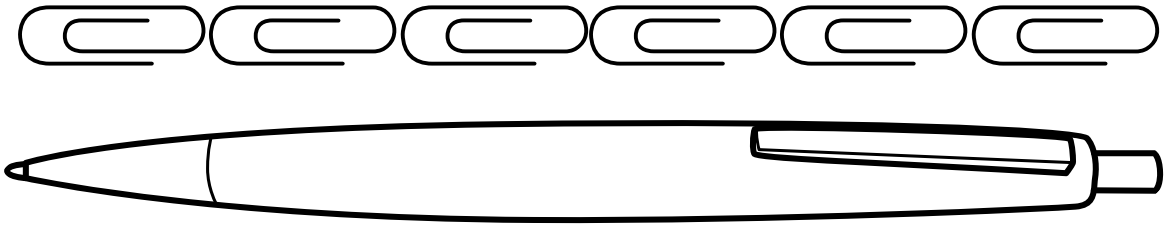

How long is the pen? /1

HEATHER HARRIES
THE EDUCATION HUB

Stage 1 Maths: Length

7

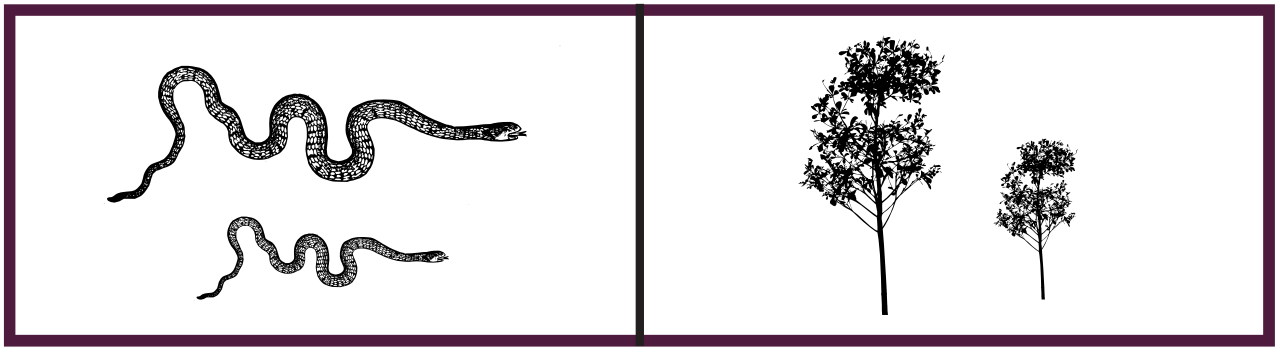

Circle the longer object /2

8

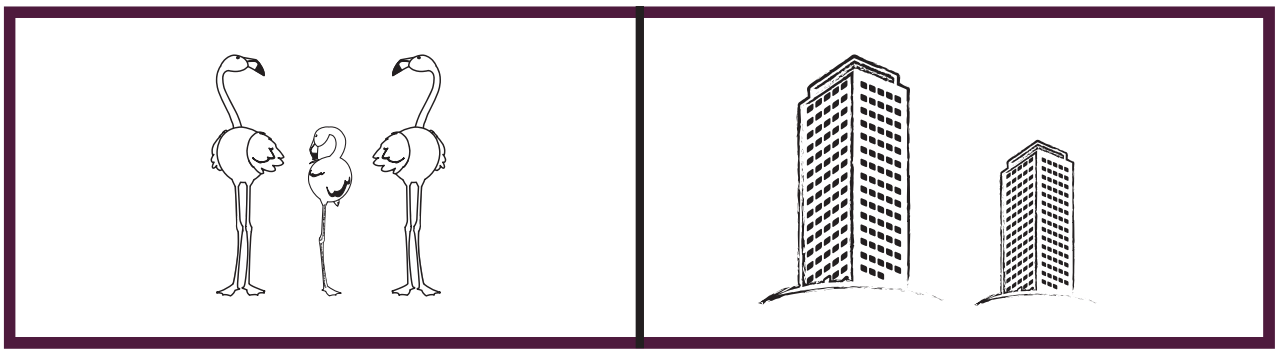

Circle the shorter object /2

9

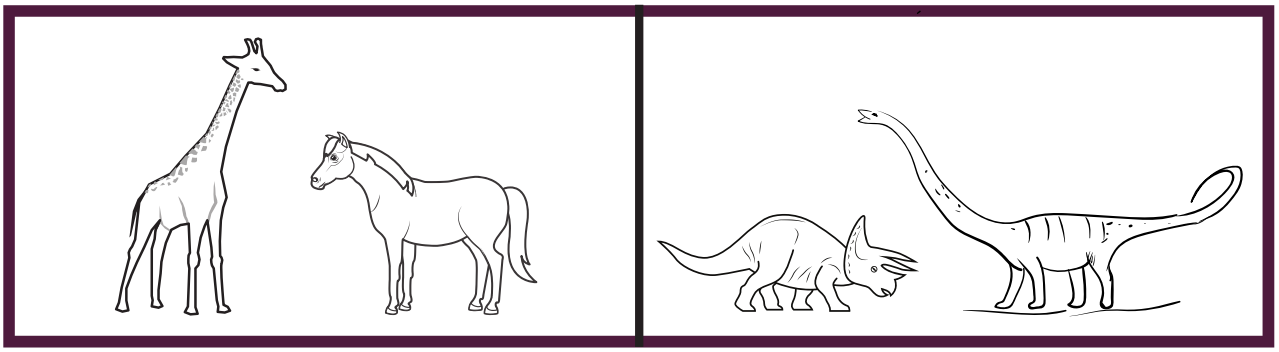

Circle the longest neck /2

Stage 1 Maths: Mass 1

1

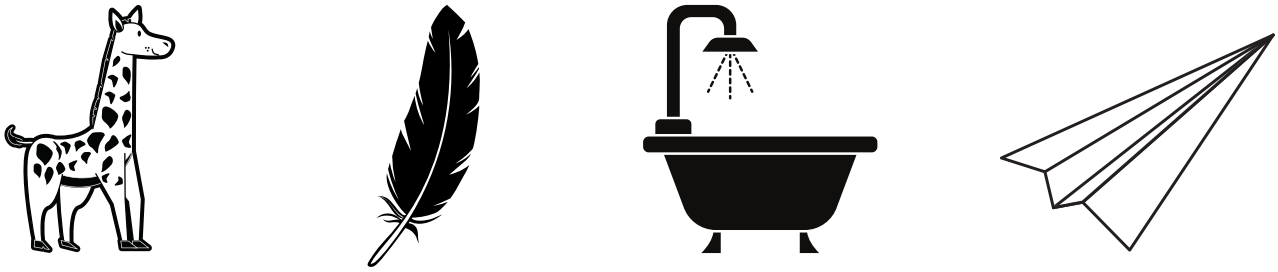

Circle the two *lightest* items:

2

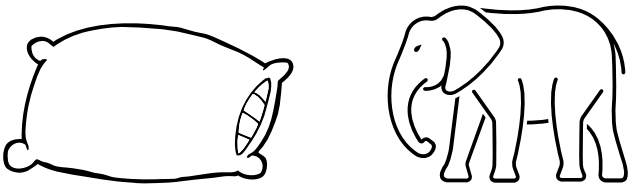

Circle the *heavier* item:

3

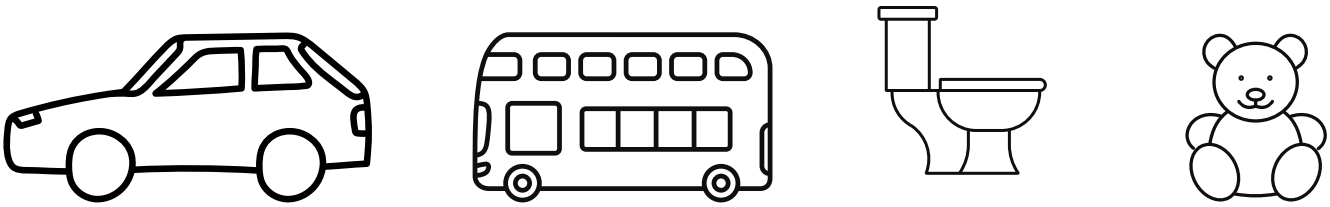

Circle the *heaviest* item:

HEATHER HARRIES
THE EDUCATION HUB

Stage 1 Maths: Mass 1

4

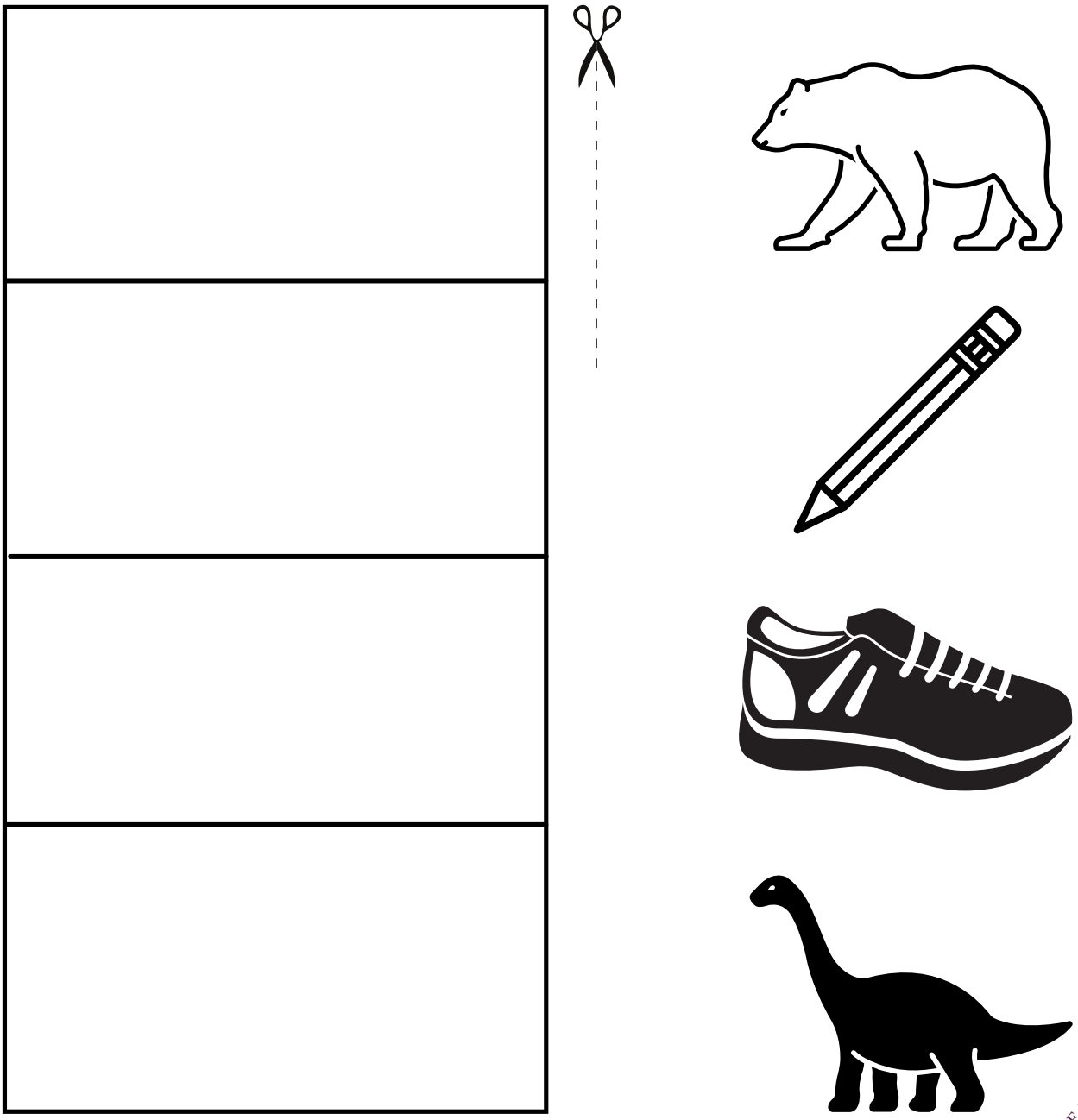

Cut and order the following items from the lightest to the heaviest

HEATHER HARRIES
THE EDUCATION HUB

Stage 1 Maths: Mass 2

1

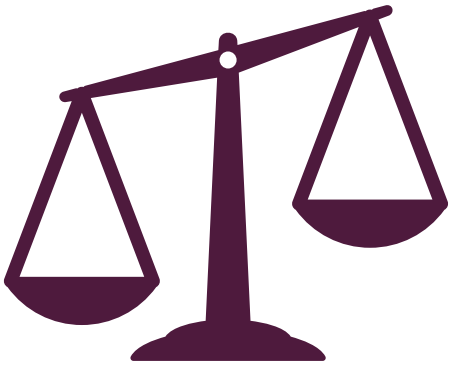

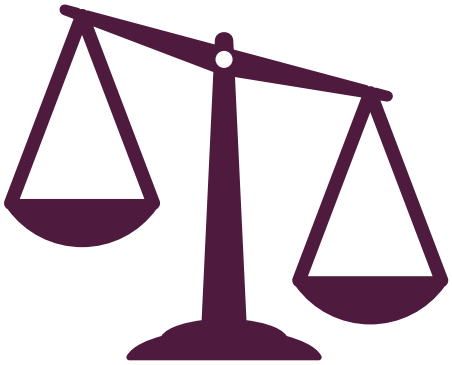

Circle the heavier sides of the pan balances below:

2

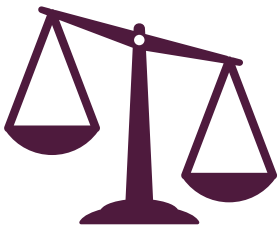

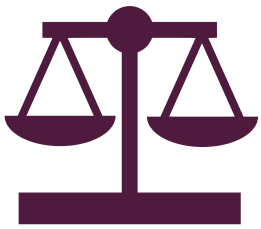

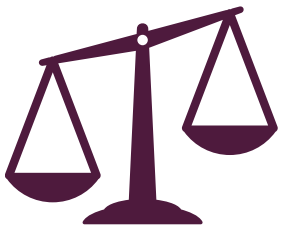

Circle the scales where the items being measured are the same mass:

HEATHER HARRIES
THE EDUCATION HUB

Stage 1 Maths: Mass 2

3

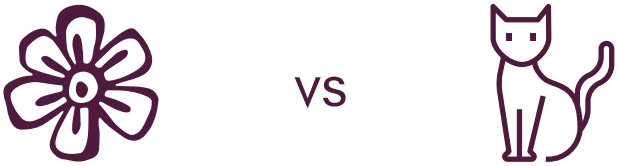

A flower and a cat were placed on separate sides of a pan balance. Draw a picture below to represent the mass difference.

HEATHER HARRIES
THE EDUCATION HUB

Stage 1 Maths: Mass 3

1 Draw two items with similar masses:

2 Draw two items that are considered light in mass:

3 Draw two items that are considered heavy in mass:

Stage 1 Maths: Time Analog

1

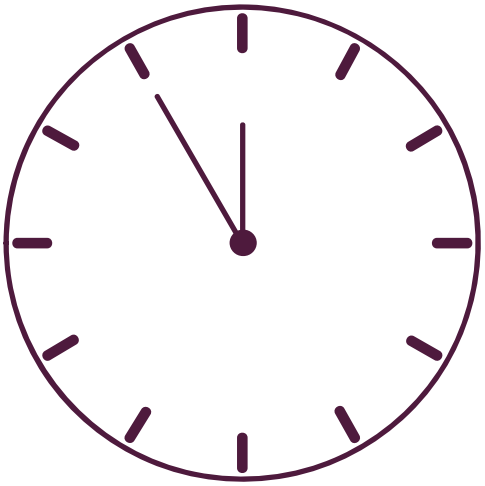

Write the numbers around the clock face in the correct position: /1

2

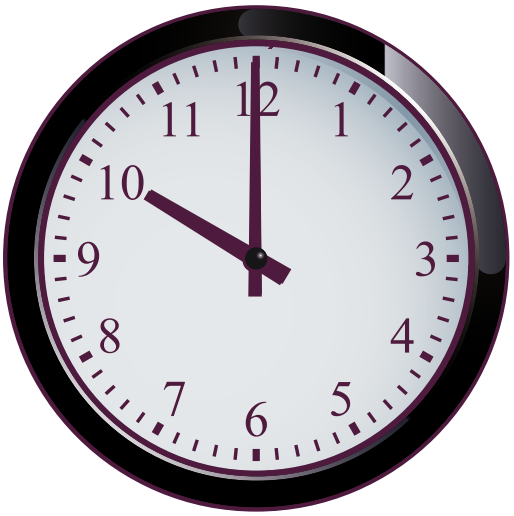

Using a RED pencil, circle the HOUR hand. Using a BLUE pencil, circle the MINUTE hand. /2

Stage 1 Maths: Time Analog

3

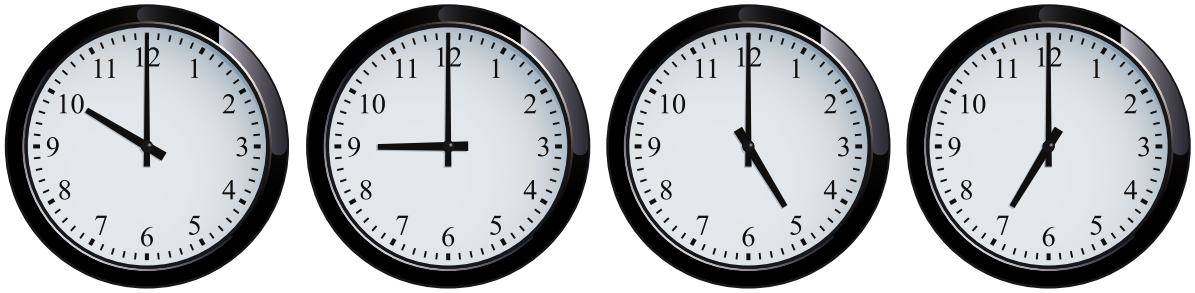

Circle the clock face that shows 9pm:

4 Show the times on the clock faces below, using the hour and minute hands to the correct length:

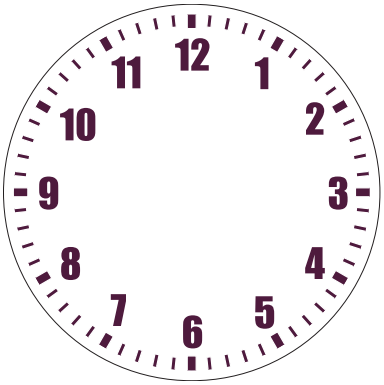

3 o'clock

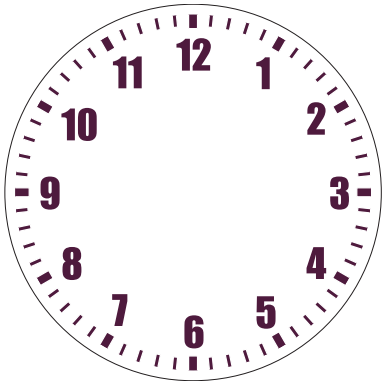

6 o'clock

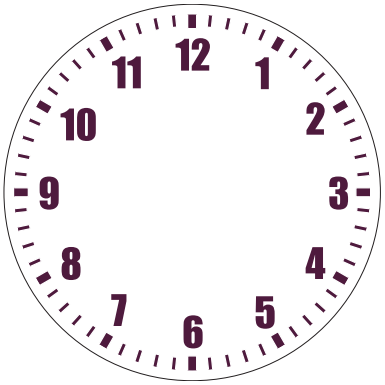

10 o'clock

HEATHER HARRIES
THE EDUCATION HUB

Stage 1 Maths: Fractions

1

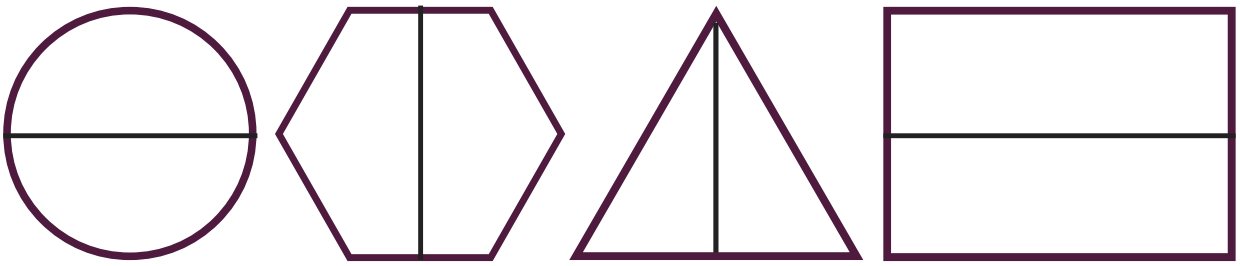

Shade one half of each shape: /4

2

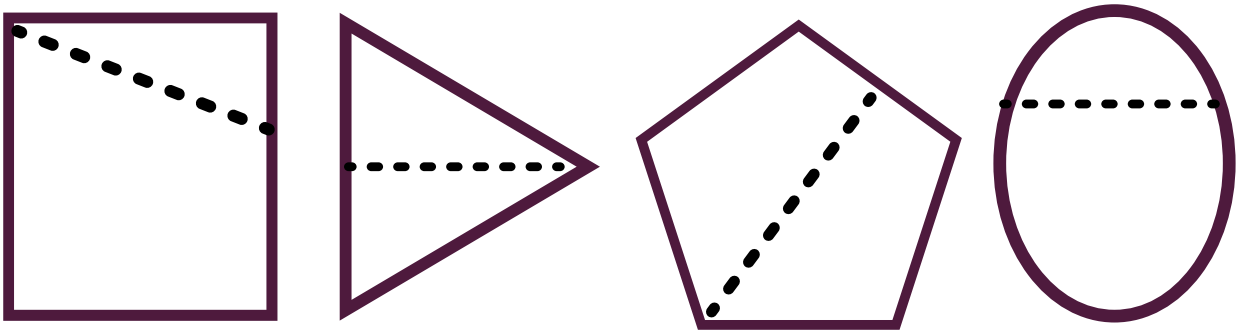

Circle shapes that show half: /2

3

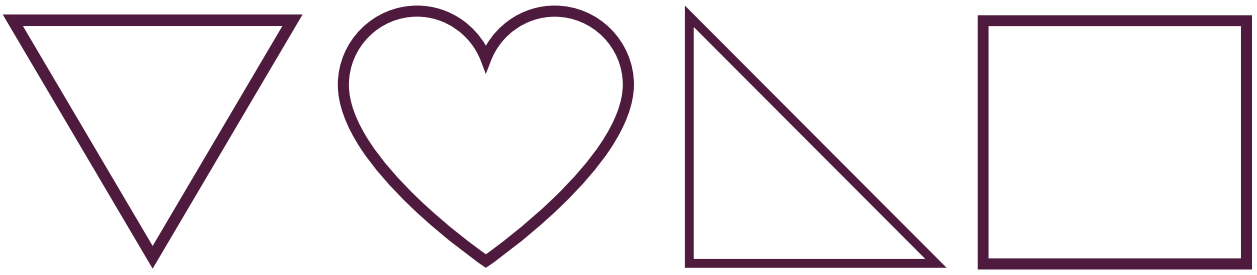

Using a ruler, draw lines to make halves of each shape: /4